# How Many?

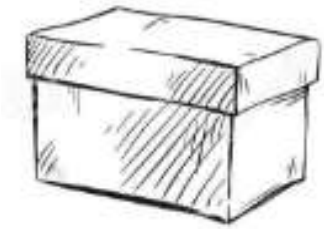

Let`s count and  circle!

three

one

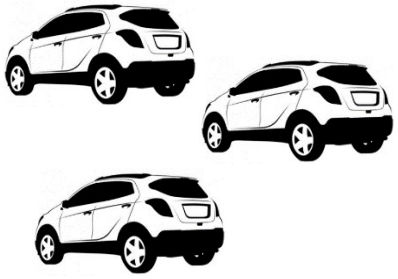

five

three

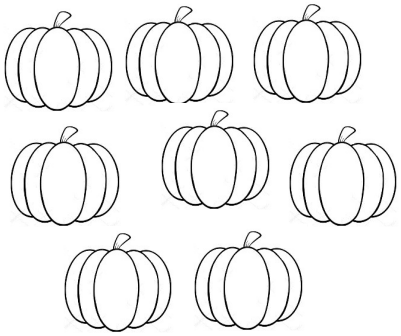

ten

eight

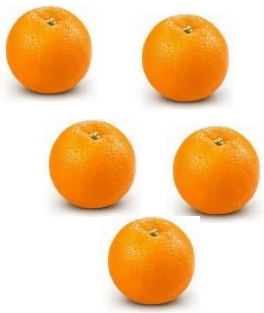

five

seven

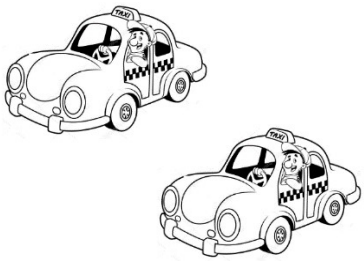

five

two

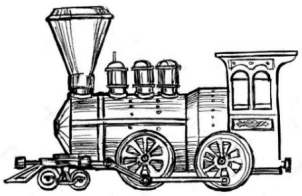

nine

one

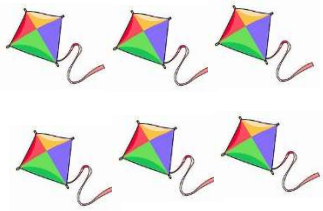

eight

six

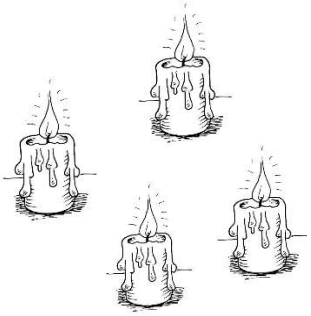

four

three