Which one is less?

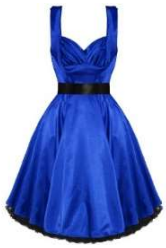

Count and circle the one which is less.

less

1

less

2

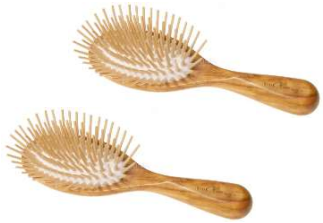

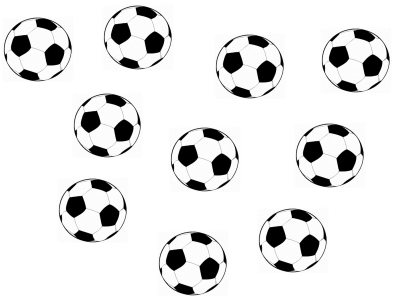

less

less

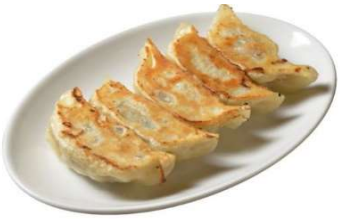

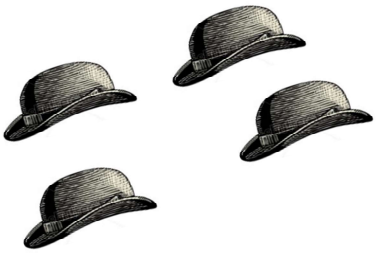

less

less

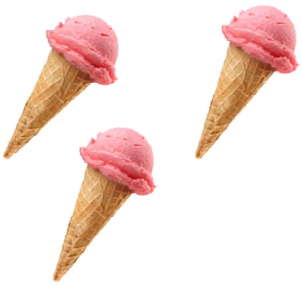

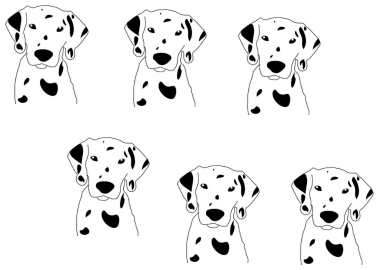

less

less

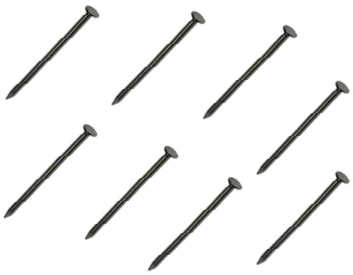

Which one is less?

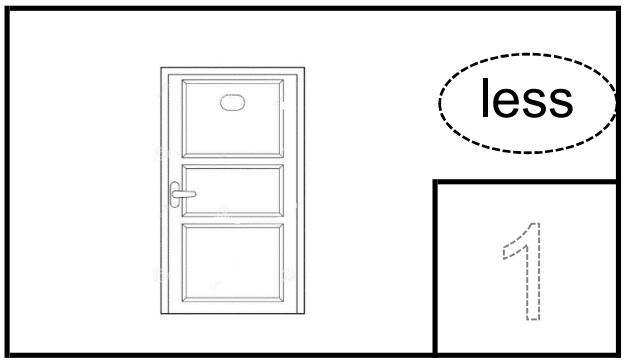

Count and circle the one which is less.

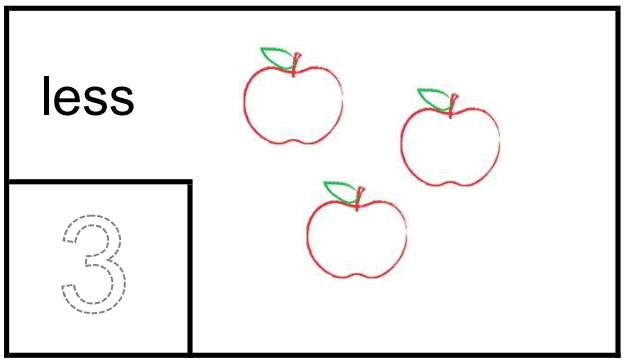

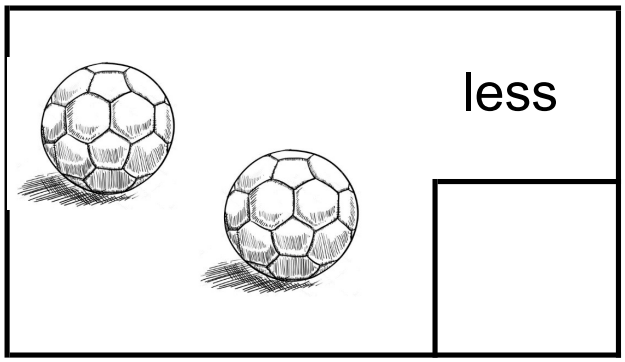

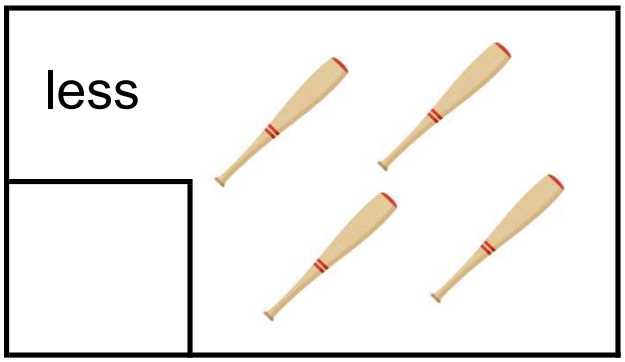

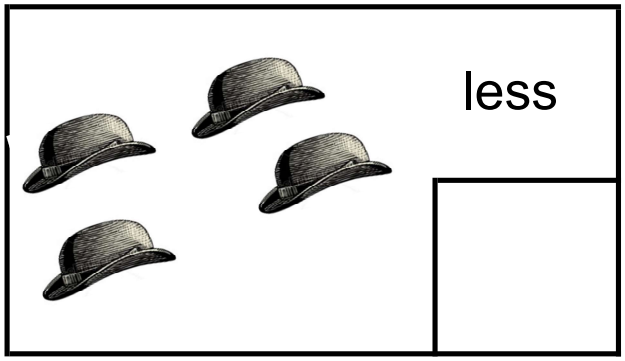

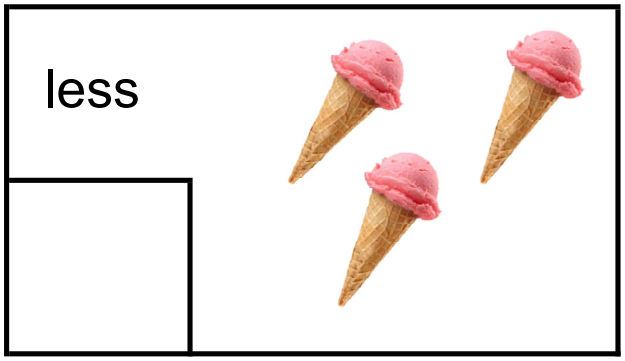

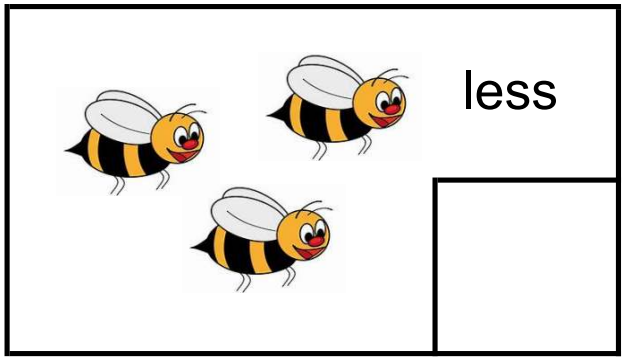

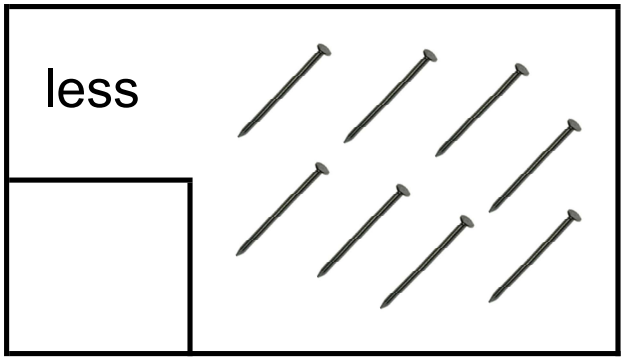

Which one is less?

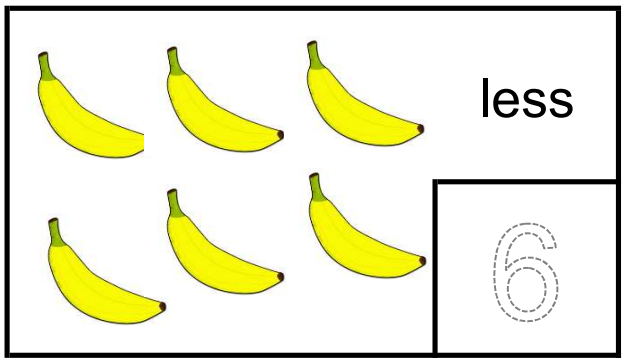

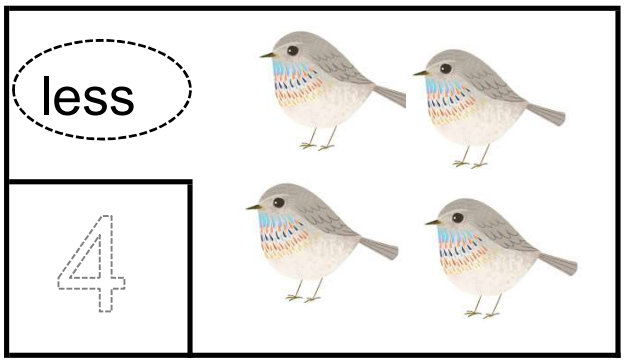

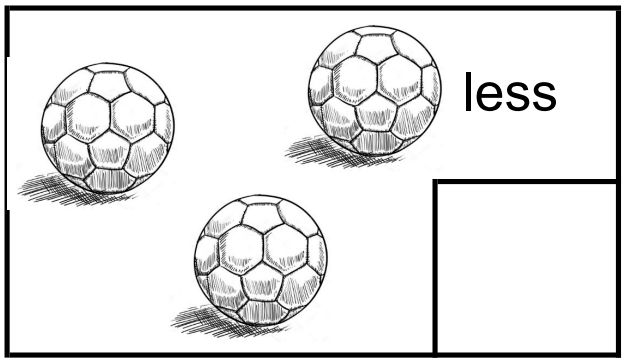

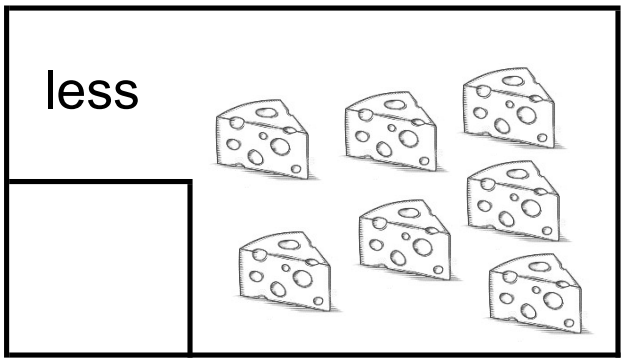

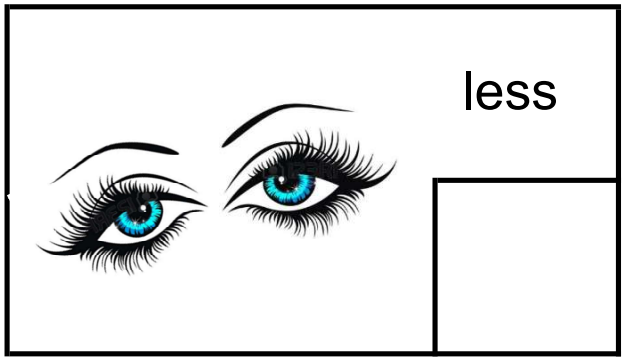

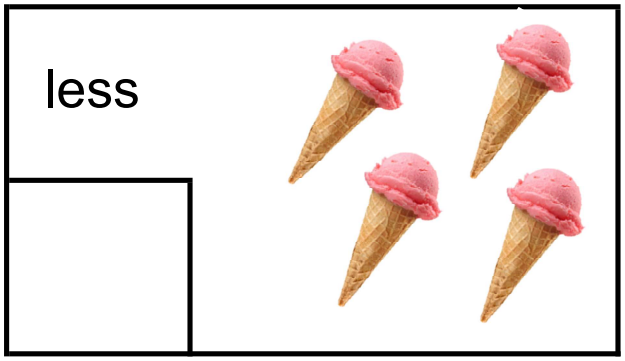

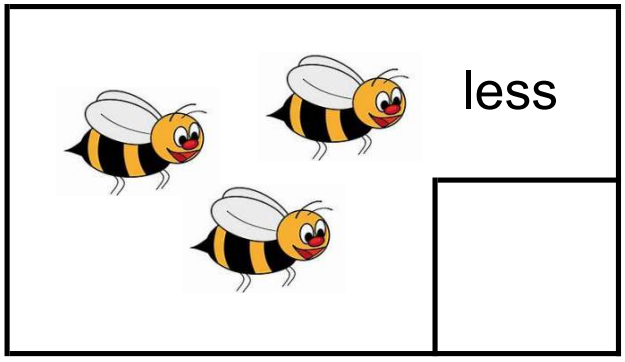

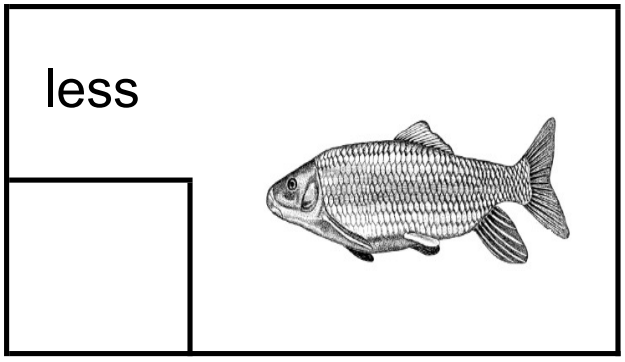

Count and circle the one which is less.

Which one is less?

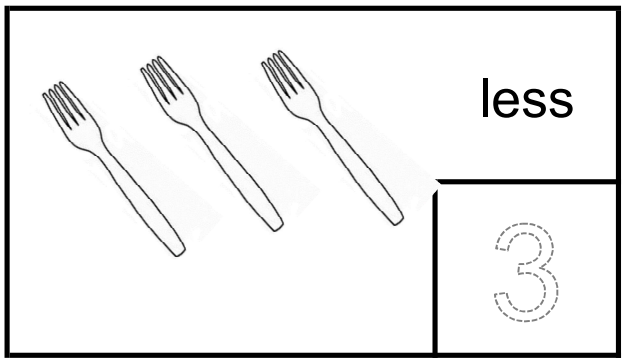

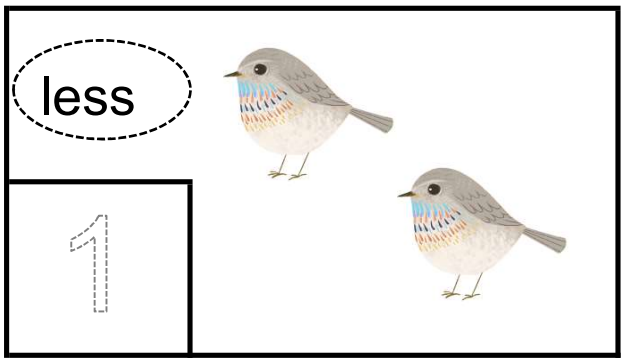

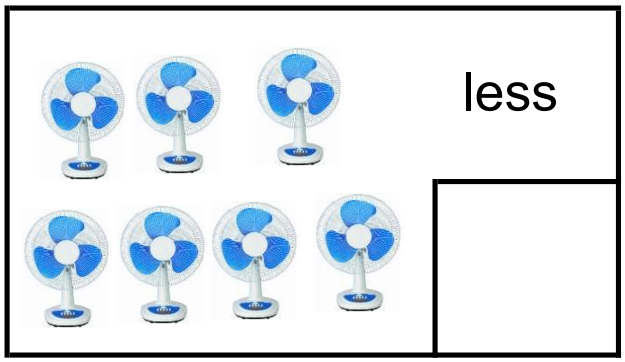

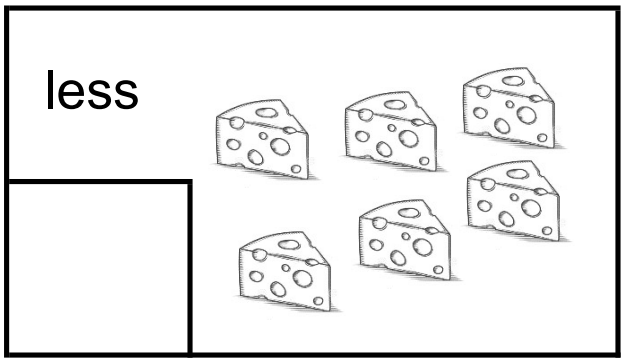

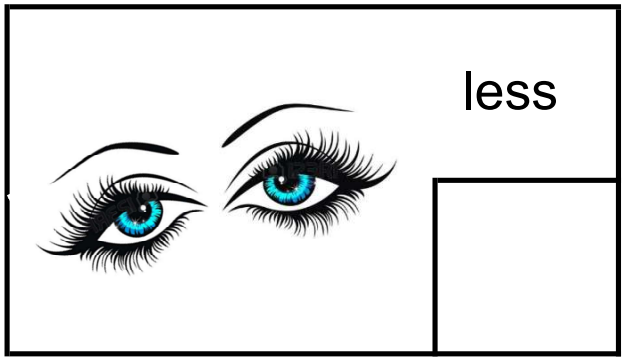

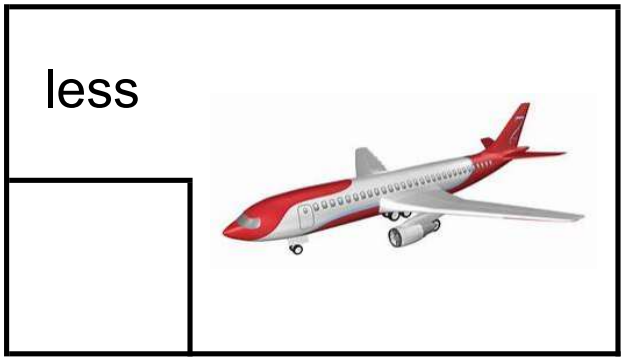

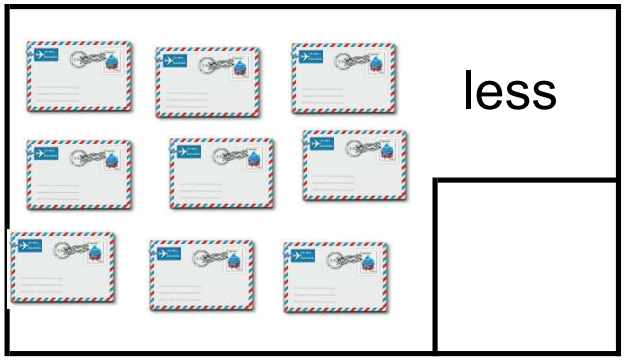

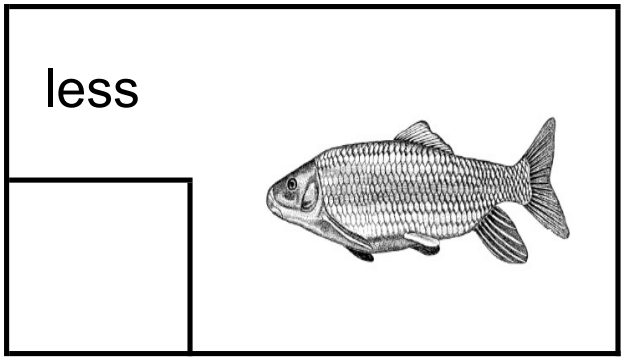

Count and circle the one which is less.

Which one is less?

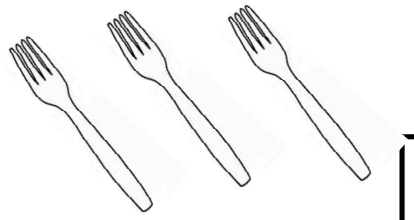

Count and circle the one which is less.

less

3

less

2

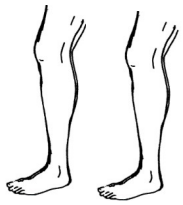

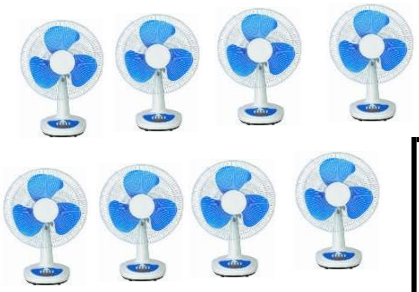

less

less

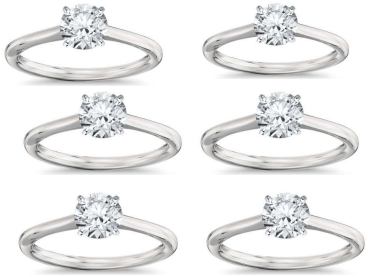

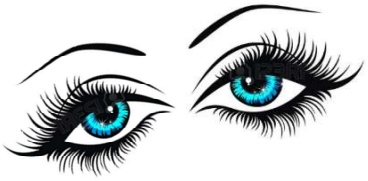

less

less

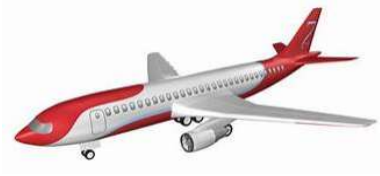

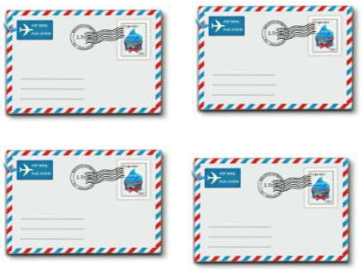

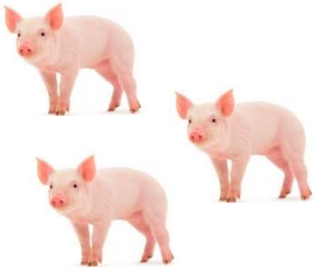

less

less