Which one is more?

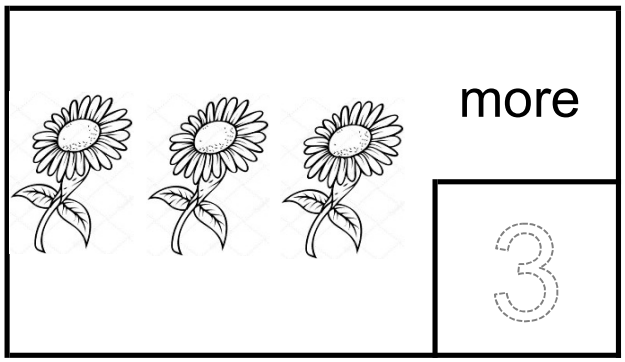

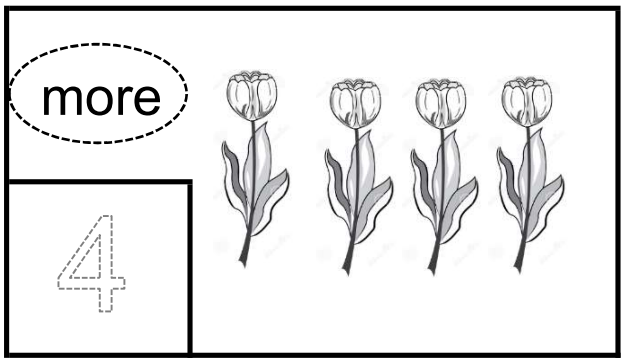

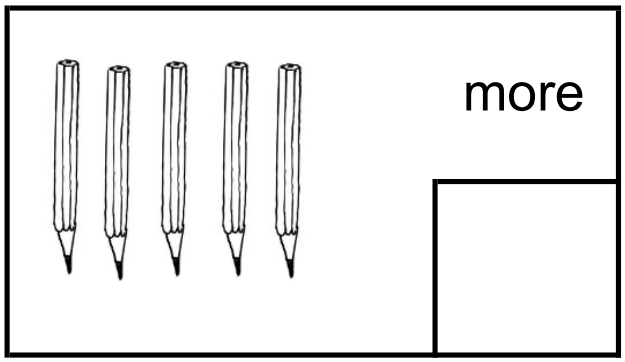

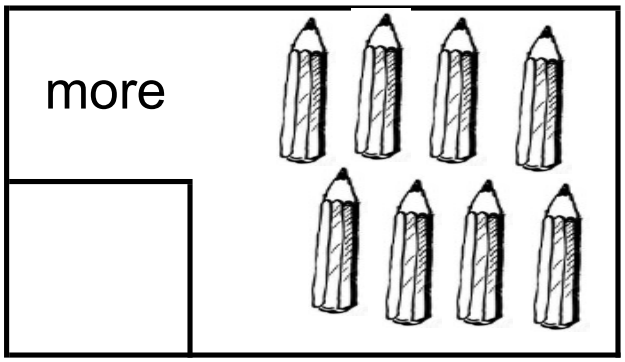

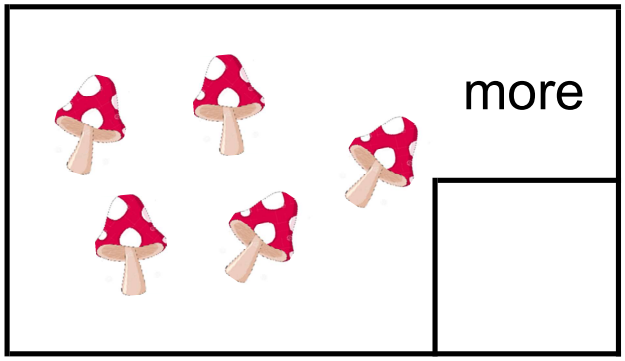

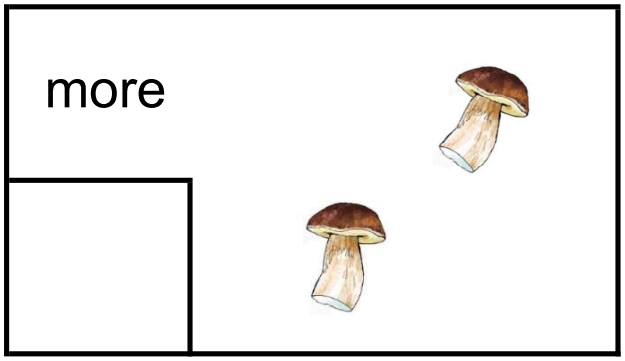

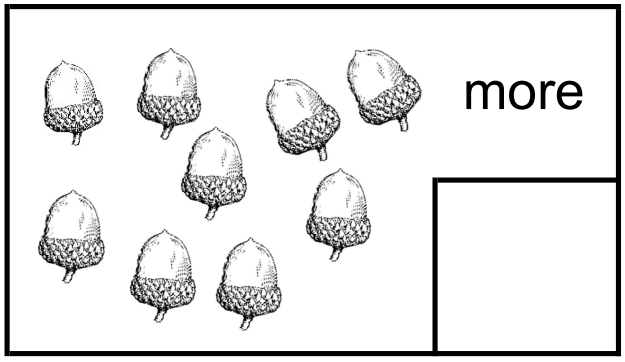

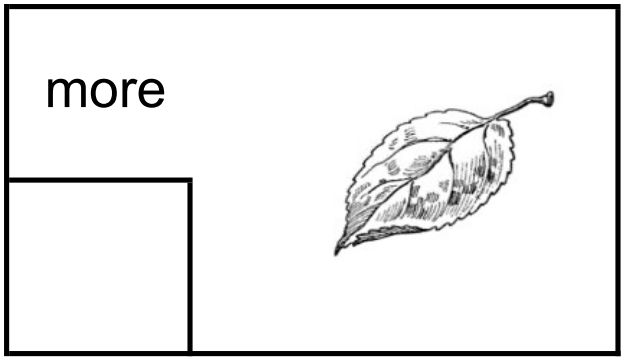

Count and circle the one which is more.

Which one is more?

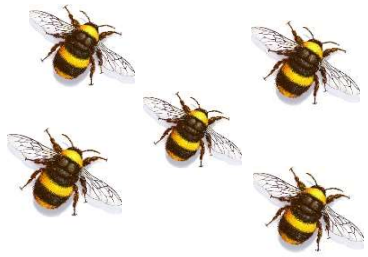

Count and circle the one which is more.

more

5

more

4

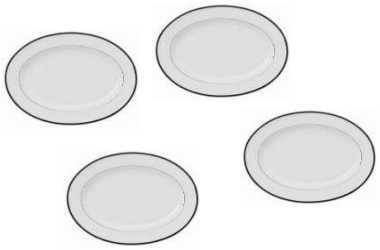

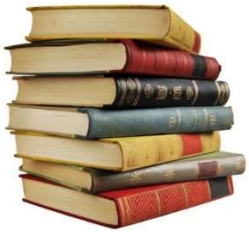

more

more

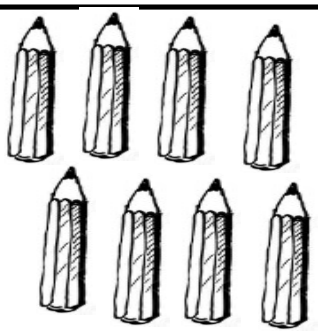

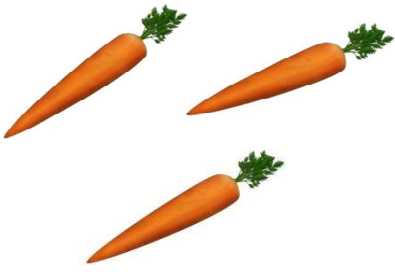

more

more

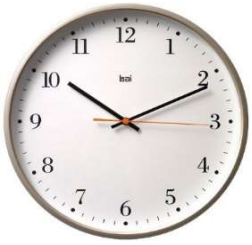

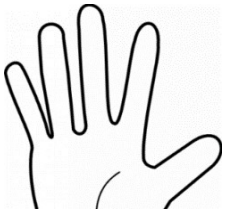

more

more

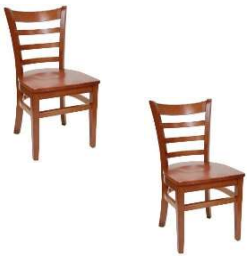

Which one is more?

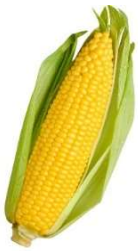

Count and circle the one which is more.

more

1

more

5

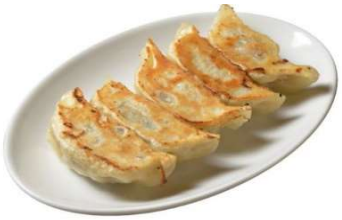

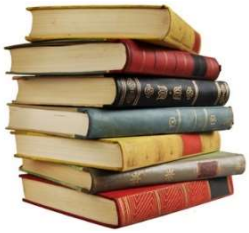

more

more

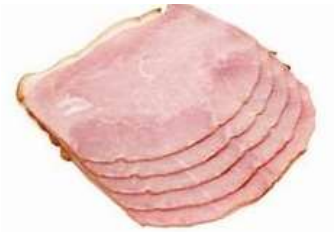

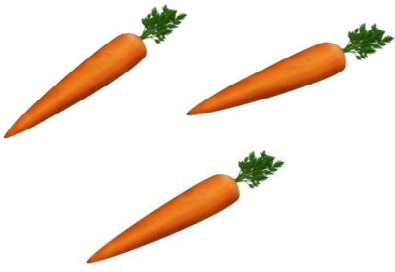

more

more

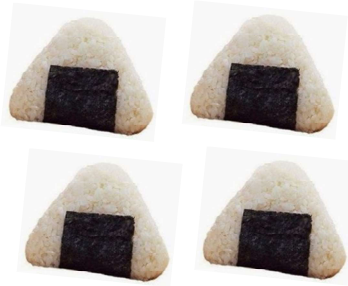

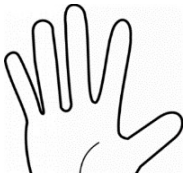

more

more

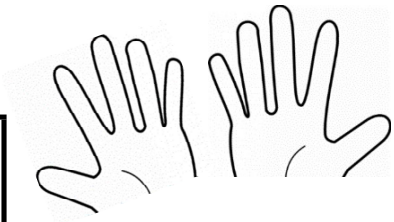

Which one is more?

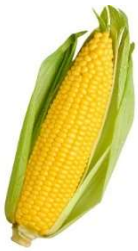

Count and circle the one which is more.

more

1

more

5

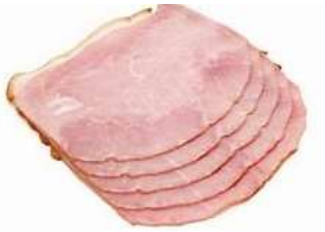

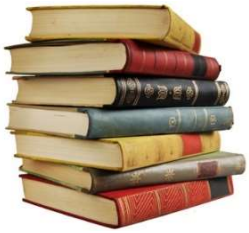

more

more

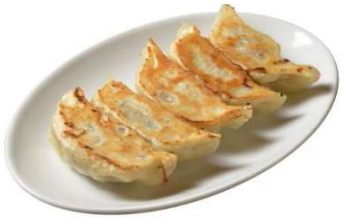

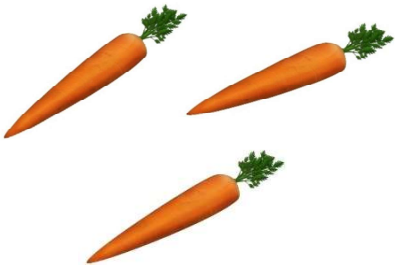

more

more

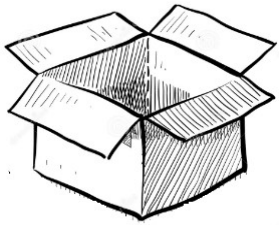

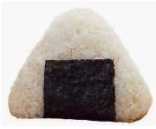

more

more

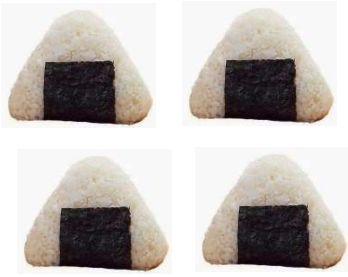

Which one is more?

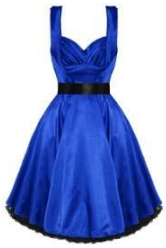

Count and circle the one which is more.

more

1

more

2

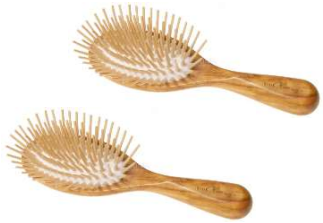

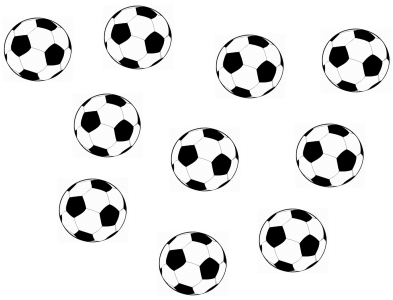

more

more

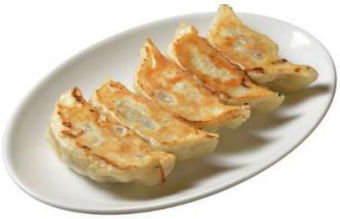

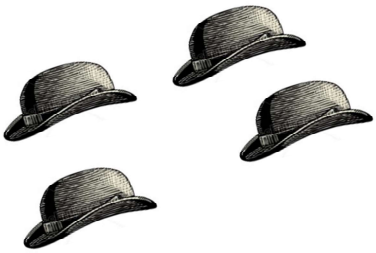

more

more

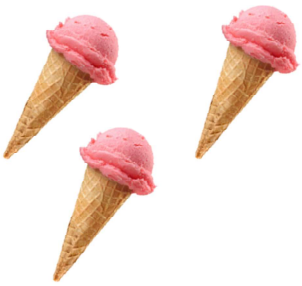

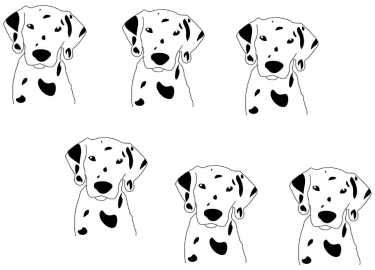

more

more

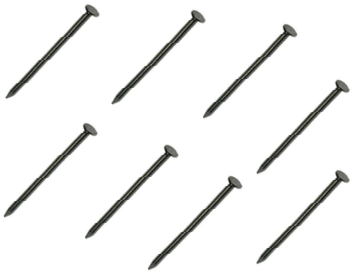